Write the time in the box next to the clock

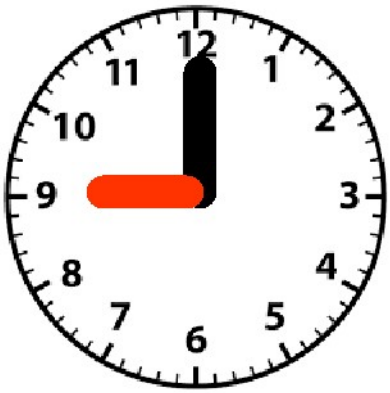

:00

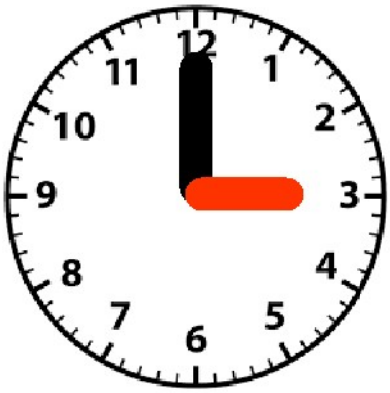

:00

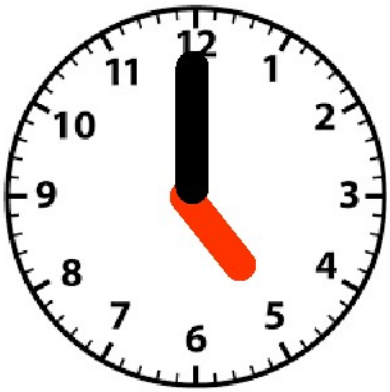

:00

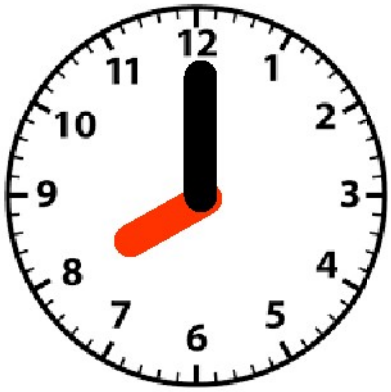

:00

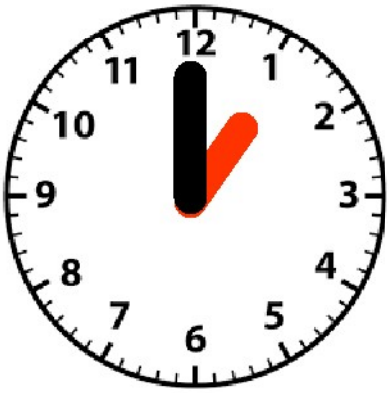

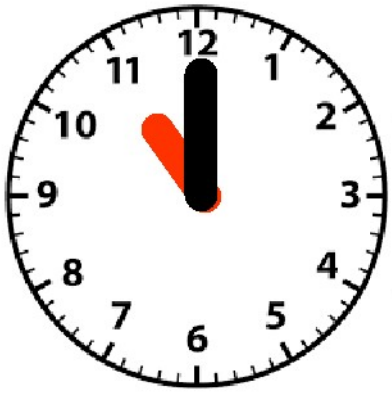

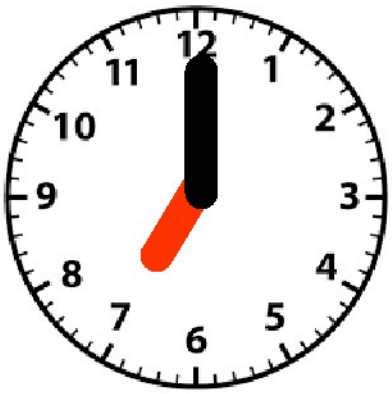

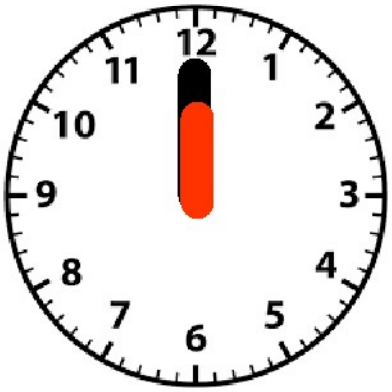

Write the time in the box next to the clock

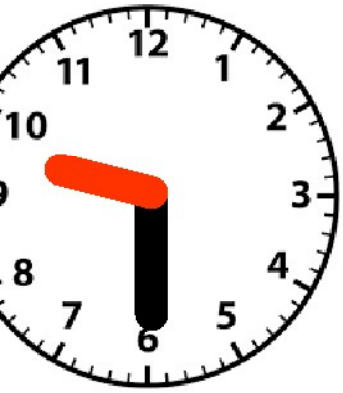

:30

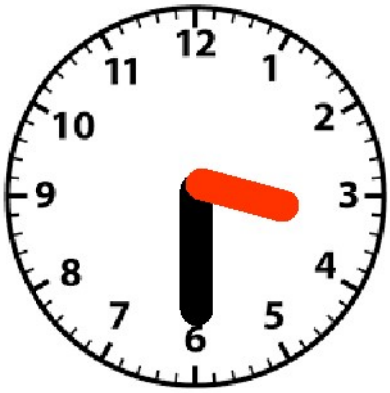

:30

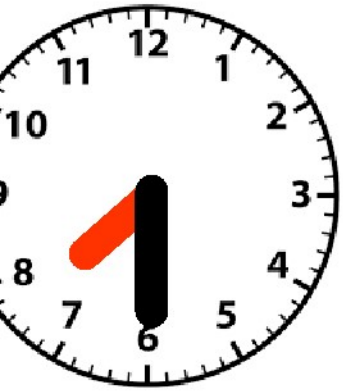

:30

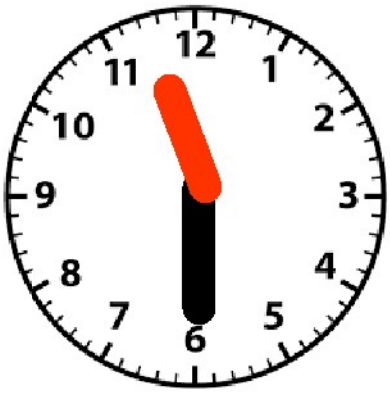

:30

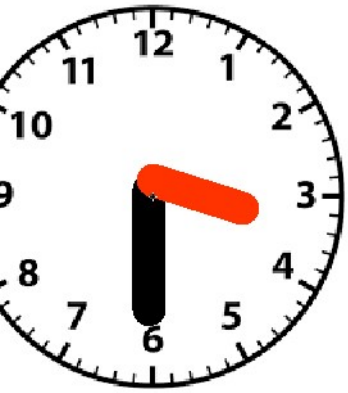

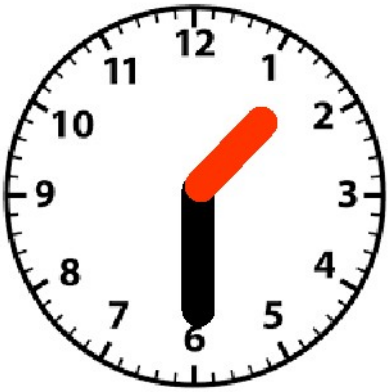

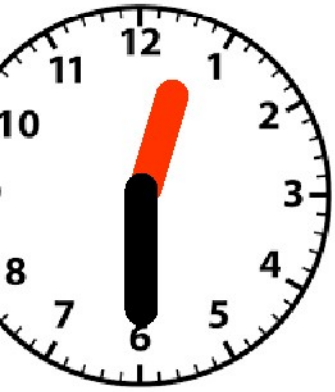

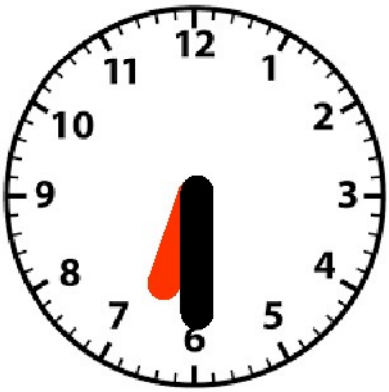

Write the time in the box next to the clock

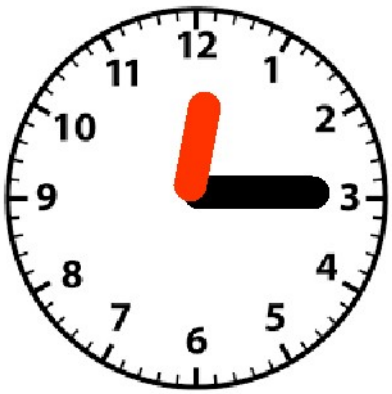

:15

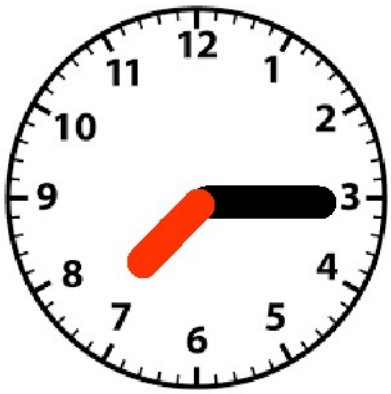

:15

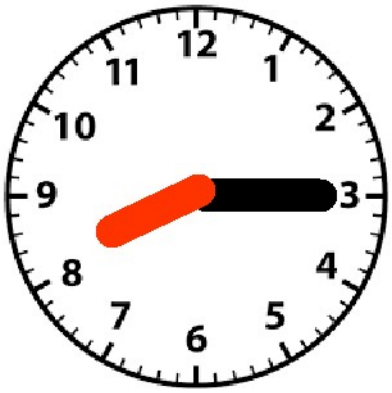

:15

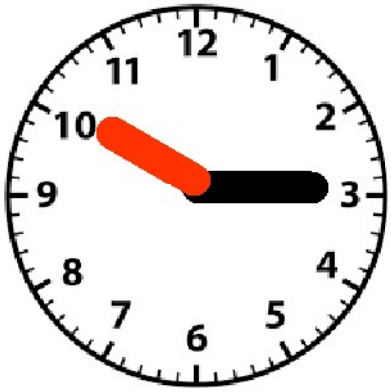

:15

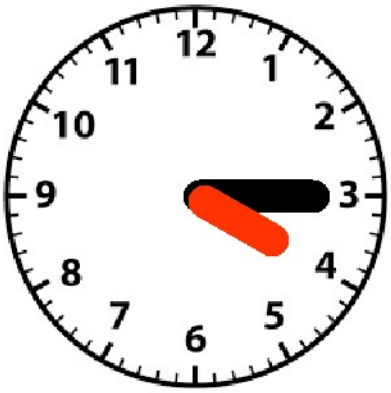

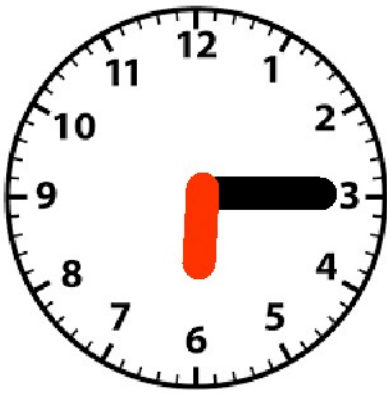

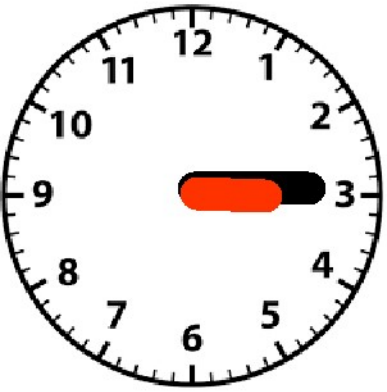

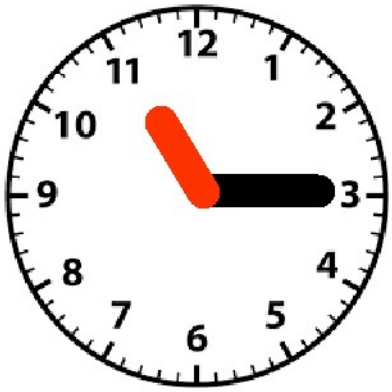

Draw the hands on the clock to match the time in the box

Write the time in the box next to the clock

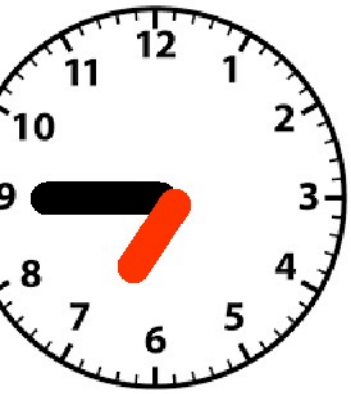

:45

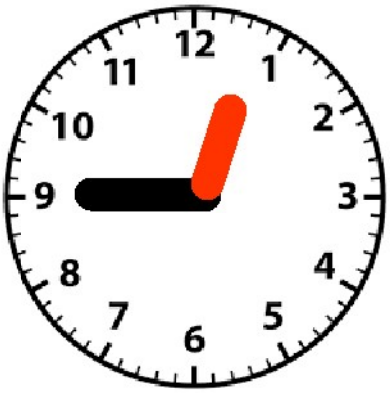

:45

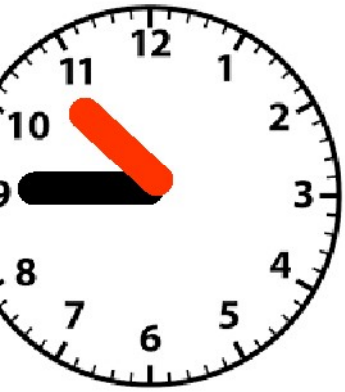

:45

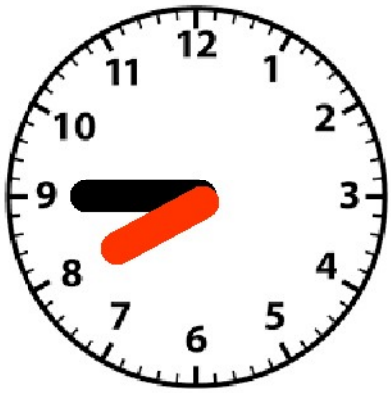

:45

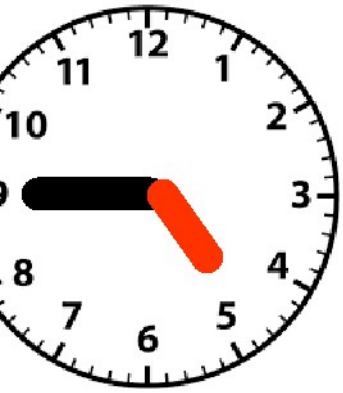

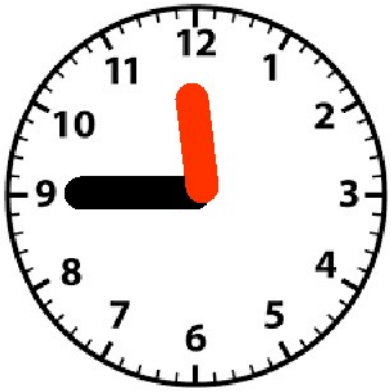

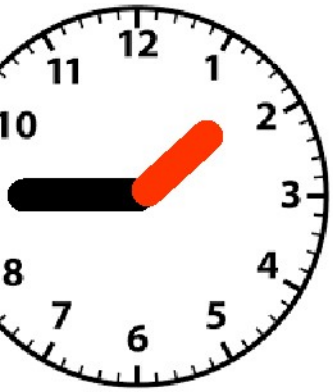

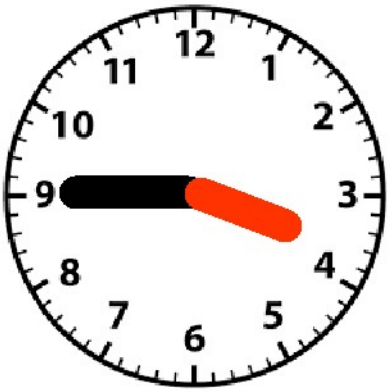

match the time in the box

1:00

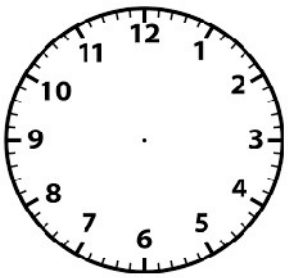

12:30

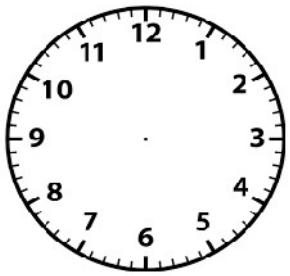

3:30

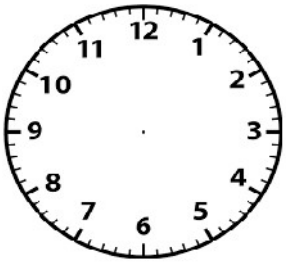

4:30

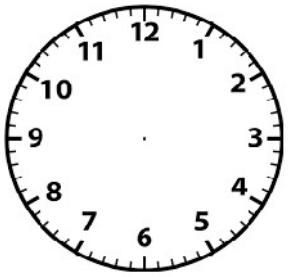

2:00

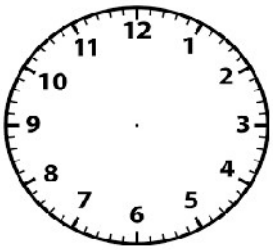

10:00

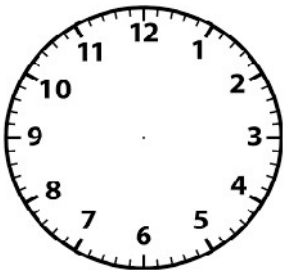

8:30

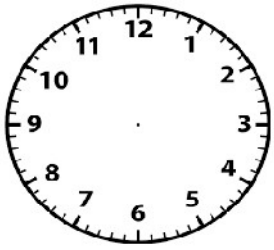

6:00

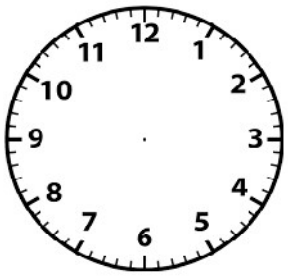

3:00

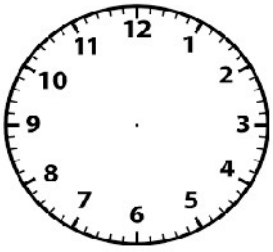

5:30

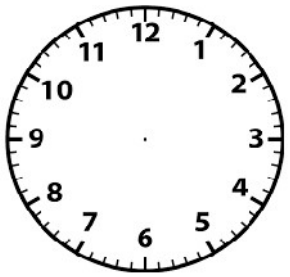

9:00

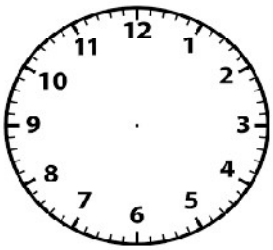

1:30

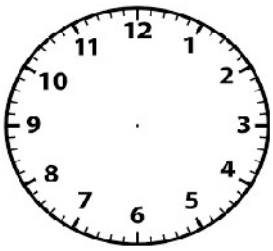

How much time has elapsed

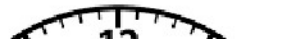

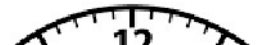

1:15

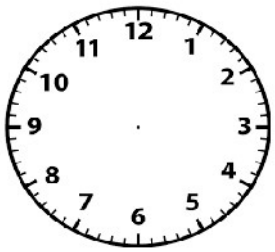

12:15

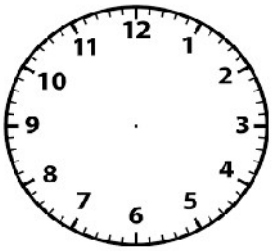

3:15

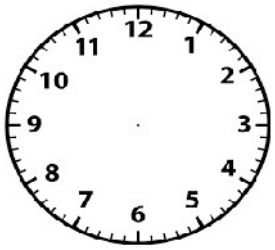

4:15

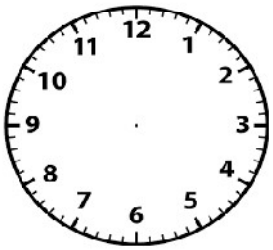

2:45

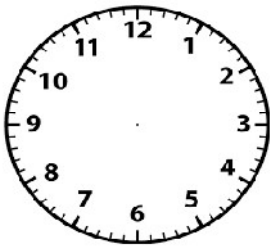

10:45

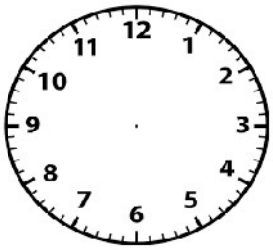

8:45

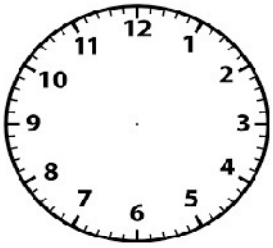

6:45

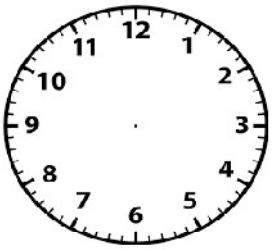

3:45

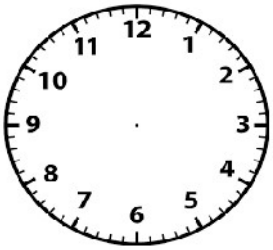

5:15

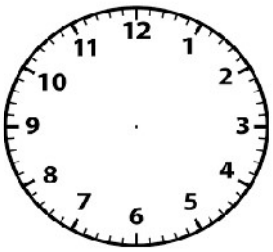

9:15

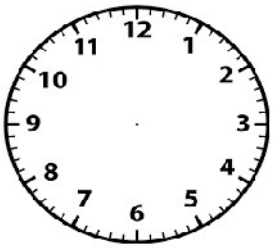

1:45

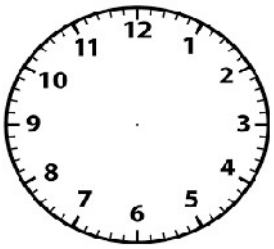

How much time has elapsed

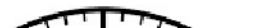

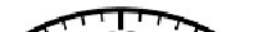

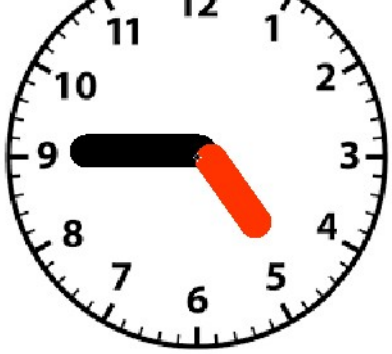

to

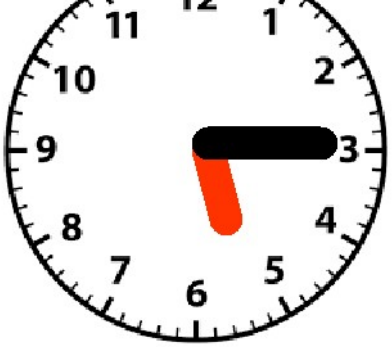

____ hr.____min.

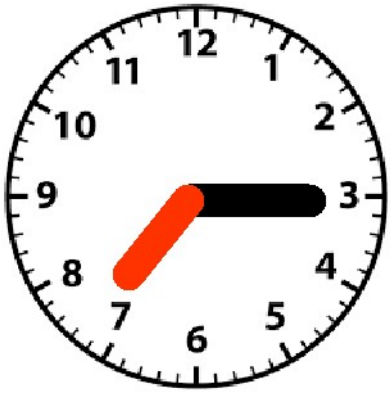

to

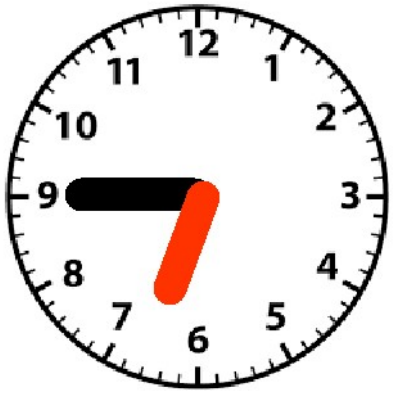

____ hr.____min.

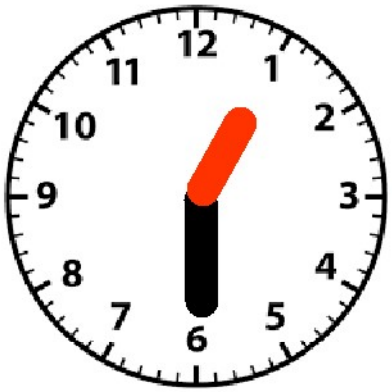

to

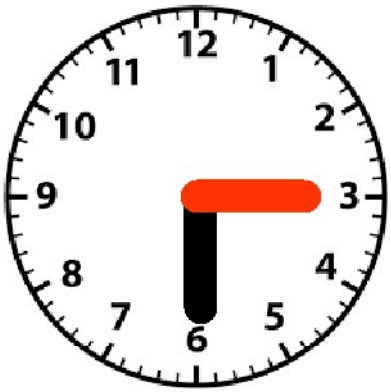

____ hr.____min.

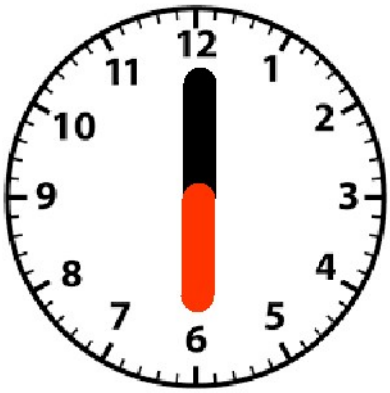

to

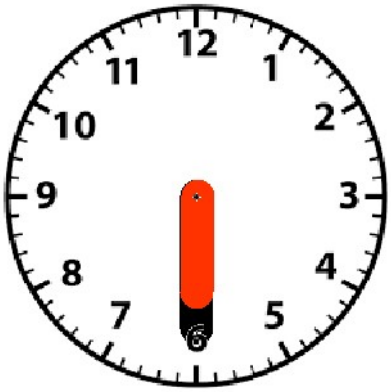

____ hr.____min.

How much time has elapsed?

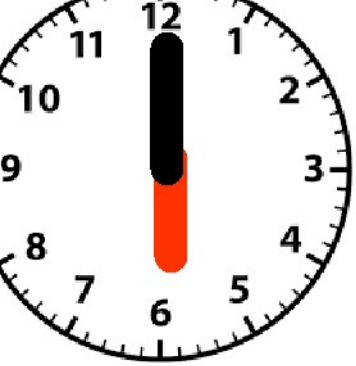

to

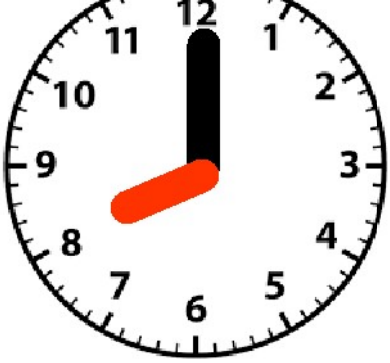

_____ hrs.

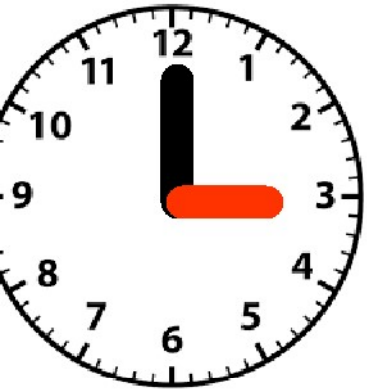

to

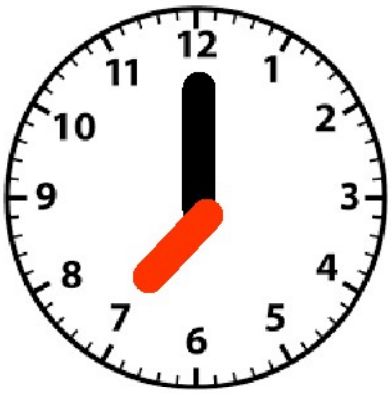

_____ hrs.

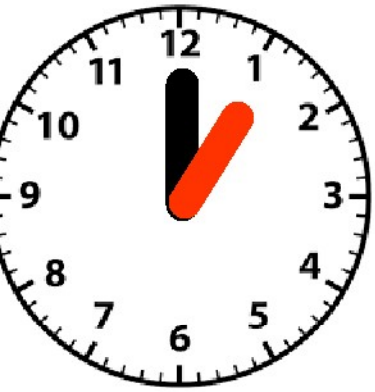

to

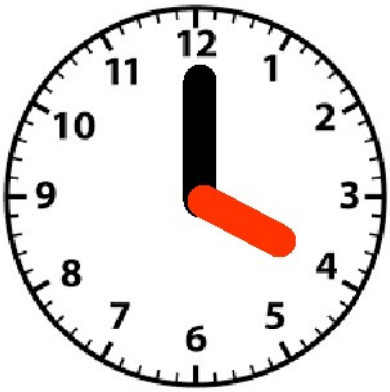

_____ hrs.

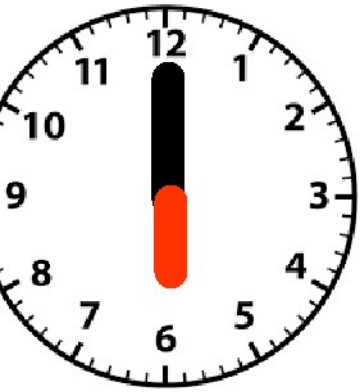

to

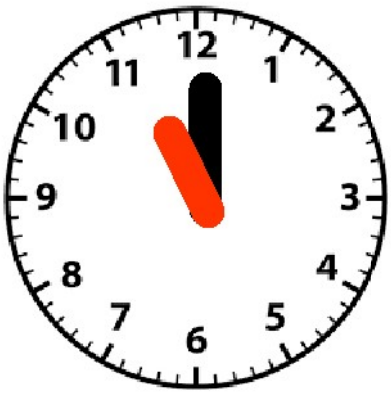

_____ hrs.

Telling Time

9:00	to	1:30	___ hr.___min.
3:30	to	4:30	___ hr.___min.
2:00	to	10:00	___ hr.___min.
8:30	to	12:00	___ hr.___min.
3:00	to	5:30	___ hr.___min.
9:00	to	1:30	___ hr.___min.

1:00

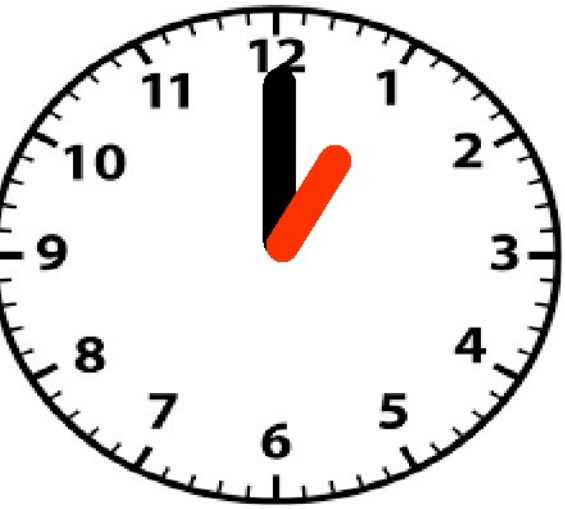

2:30

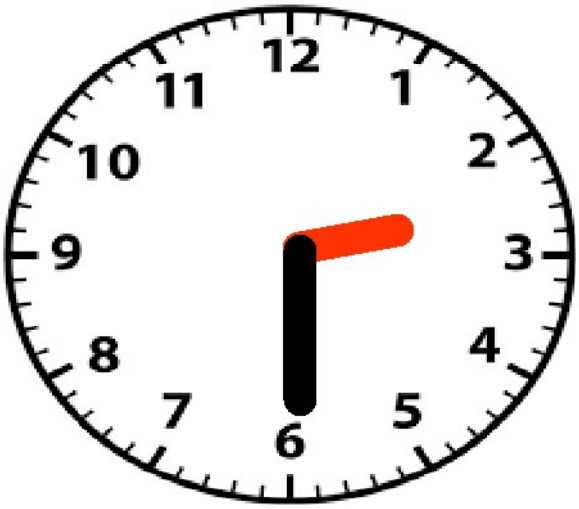

7:45

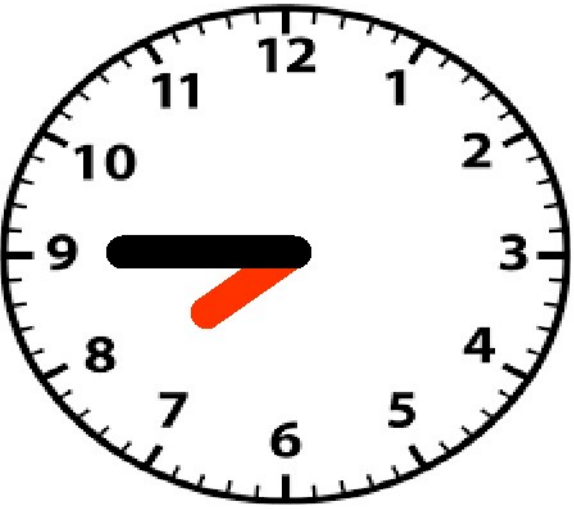

4:15

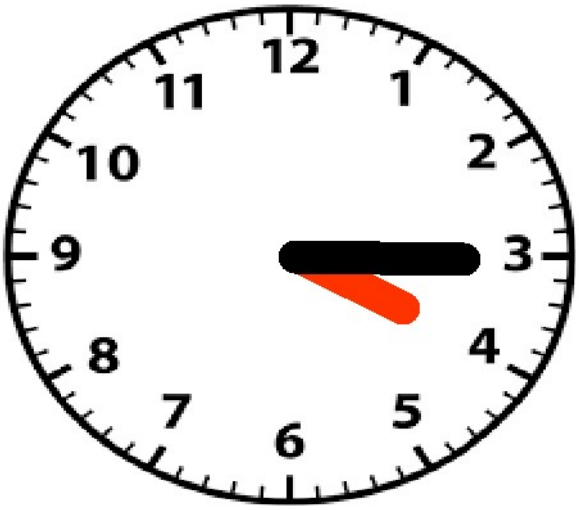